Problem 1:

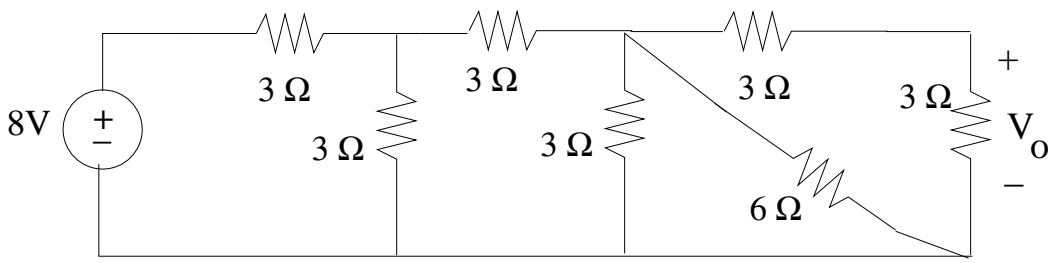

Find V_o in the following circuit using linearity and the assumption that $V_o = 1$V.

Problem 2:

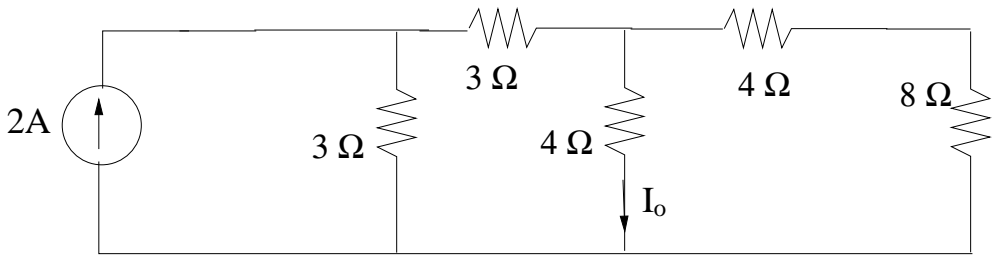

Find I_o in the following circuit using linearity and the assumption that $I_o = 1$A.

Problem 3:

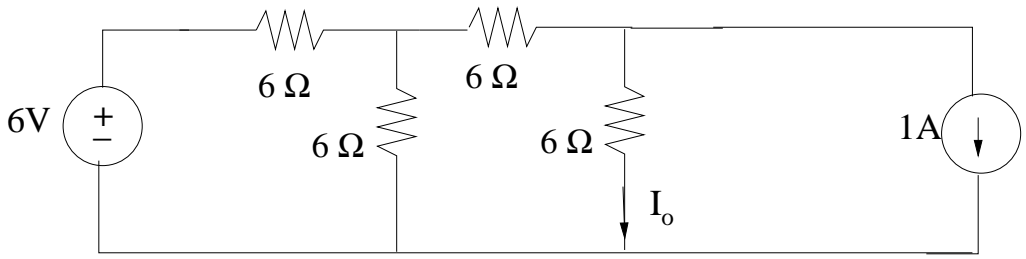

Find I_o in the following circuit using source transformation.

Problem 4:

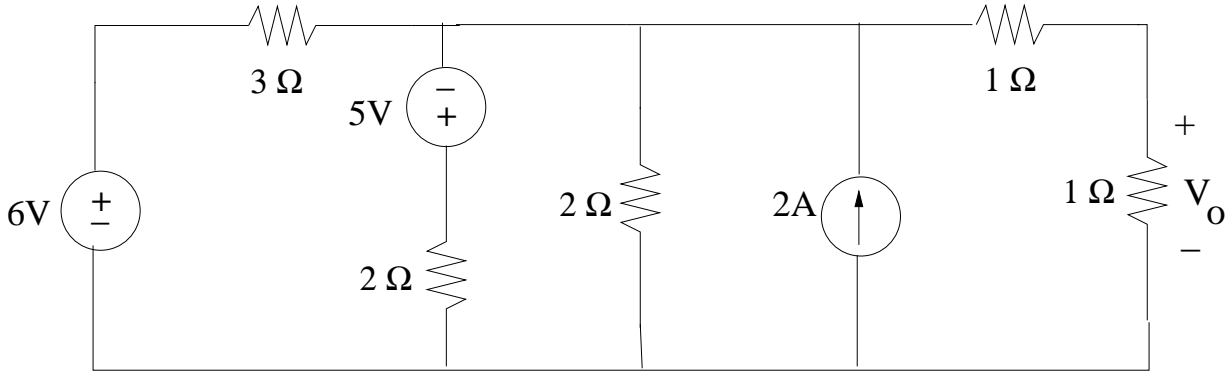

Find V_o in the following circuit using source transformation.